National curriculum tests

Key stage 2

Practice Paper: Reasoning R5

First name						
Middle name						
Last name						
Date of birth	Day		Month		Year	
School name						

IMPROVING MATHEMATICS EDUCATION SINCE 2004

Contains public sector information licensed under the Open Government Licence v3.0'
Copyright 2016 Emaths | www.emaths.co.uk | For Free Educational Use Only

Key Stage 2 National Curriculum Tests - Practice Paper - Reasoning

Instructions

You **may not** use a calculator to answer any questions in this test.

Questions and answers

You have **40 minutes** to complete this test.

Follow the instructions for each question.

Work as quickly and as carefully as you can.

If you need to do working out, you can use the space around the question.
Do not write over any barcodes.

Some questions have a method box like this:

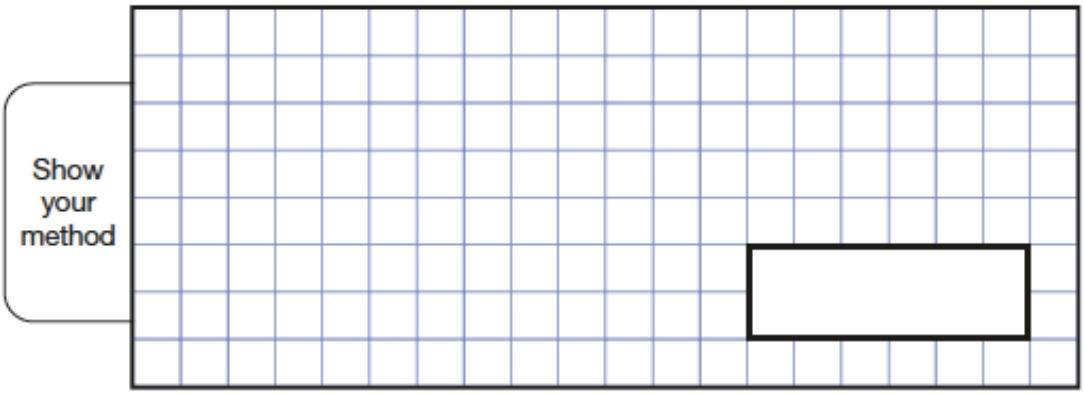

For these questions you may get a mark for showing your method.

If you cannot do one of the questions, **go on to the next one.**
You can come back to it later, if you have time.

If you finish before the end, **go back and check your work.**

Marks

The number under each line at the side of the page tells you the maximum number of marks for each question.

Copyright 2016 Emaths | www.emaths.co.uk | For Free Educational Use Only

1 Write the missing number.

One is done for you.

320 —is 40 more than→ 280

☐ —is 40 more than→ 216

1 mark

2 A packet of paper has 230 sheets

5 children each take 7 sheets

How many sheets of paper are left in the packet?

Show your method

2 marks

Copyright 2016 Emaths | www.emaths.co.uk | For Free Educational Use Only

3

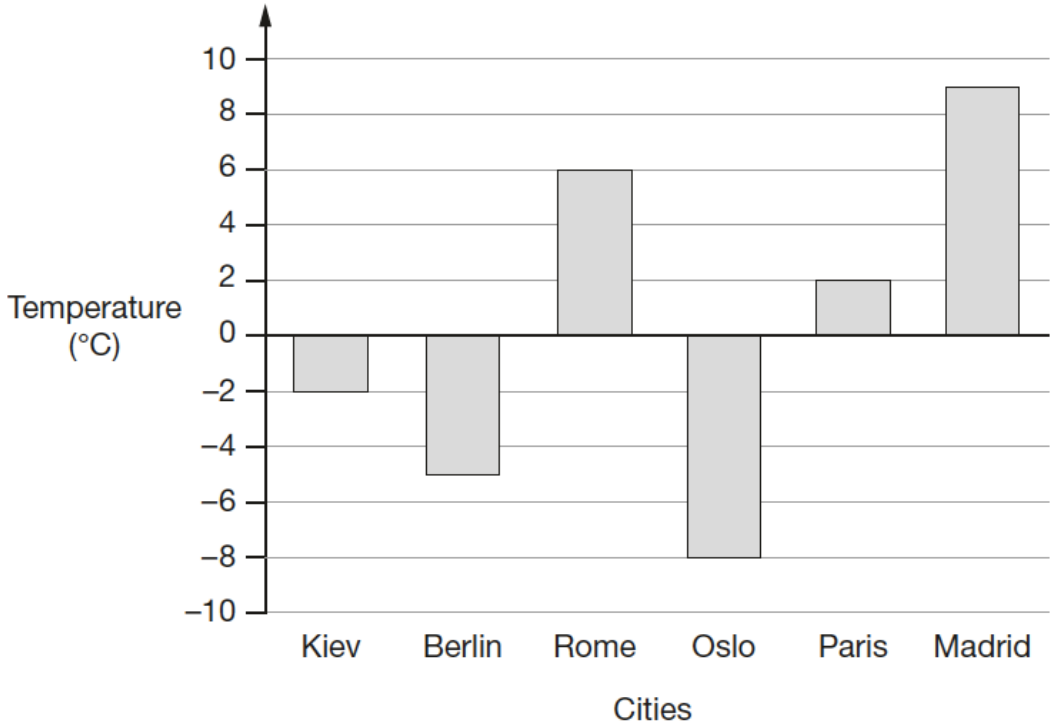

This graph shows the temperature in six cities on a day in January.

Which city was 11 degrees **warmer** than **Kiev?**

_____

1 mark

What was the **difference** between the temperature in **Kiev** and the temperature in **Paris?**

^{o} C

1 mark

Copyright 2016 Emaths | www.emaths.co.uk | For Free Educational Use Only

4

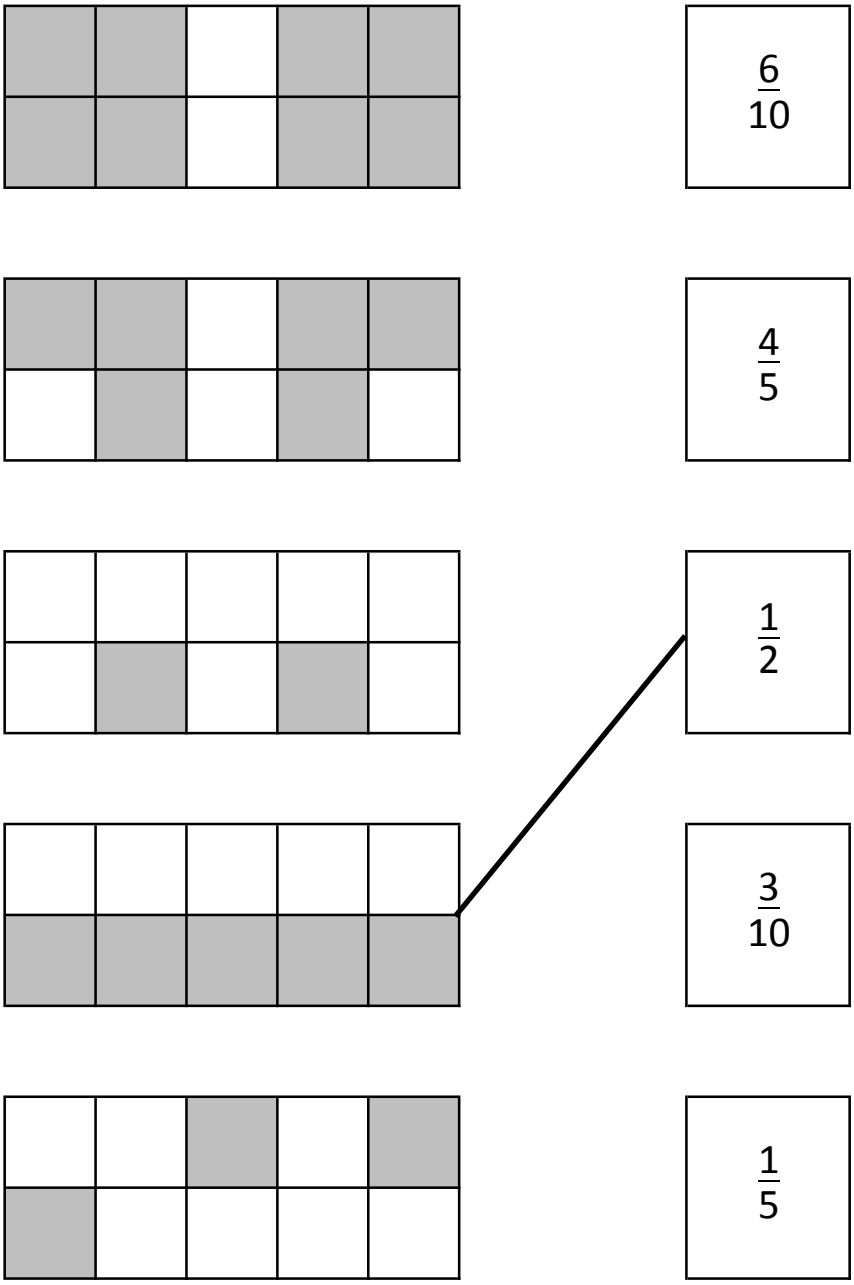

Here are some shapes made of squares.

A fraction of each shape is shaded.

Match each shape to its equivalent fraction.

One has been done for you.

2 marks

Copyright 2016 Emaths | www.emaths.co.uk | For Free Educational Use Only

5 What is **432** minutes in hours and minutes?

hours	minutes

1 mark

6

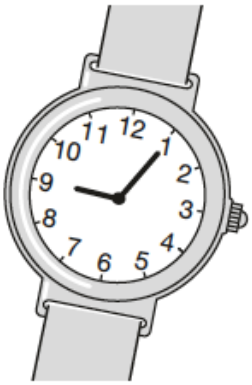

Bill's watch shows five minutes past nine.

The watch is twenty minutes fast

What is the correct time?

1 mark

Copyright 2016 Emaths | www.emaths.co.uk | For Free Educational Use Only

7 In the squares, write a multiple that belongs to each set.

One has been done for you.

numbers from 1 to 99	multiple of	**20**	40
numbers from 101 to 199	multiple of	**40**	
numbers from 201 to 299	multiple of	**10**	
numbers from 301 to 399	multiple of	**30**	

2 marks

Copyright 2016 Emaths | www.emaths.co.uk | For Free Educational Use Only

8

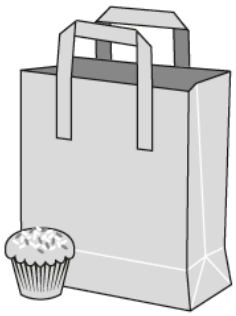

Amber bakes cakes and sells them in bags.

She uses this formula to work out how much to charge for one bag of cakes.

Cost = number of cakes × 22 p + 15 p for the bag

How much will a bag of 20 cakes cost?

£

1 mark

Paul buys a bag of cakes for £3.45

Use the formula to calculate how many cakes are in the bag.

Show your method

cakes

2 marks

Copyright 2016 Emaths | www.emaths.co.uk | For Free Educational Use Only

9

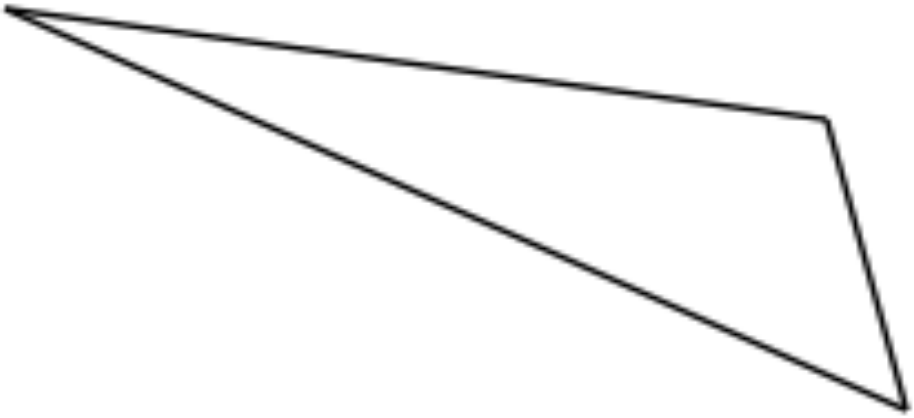

Here is a triangle.

Measure the shortest side accurately, in centimetres.

cm

1 mark

Measure the largest angle.

°

1 mark

Copyright 2016 Emaths | www.emaths.co.uk | For Free Educational Use Only

10 Write the missing digits to make this long multiplication correct.

		4	□
×		□	7
	3	2	2
	9	2	0
1	2	4	2

2 marks

Copyright 2016 Emaths | www.emaths.co.uk | For Free Educational Use Only

11 Here is a number written in Roman numerals.

CCIX

Write the number in figures

1 mark

12 What number is halfway between 1.2 and 2.9 ?

1 mark

13 Round 535,991

to the nearest 10,000

to the nearest 1,000

to the nearest 100

2 marks

Copyright 2016 Emaths | www.emaths.co.uk | For Free Educational Use Only

14

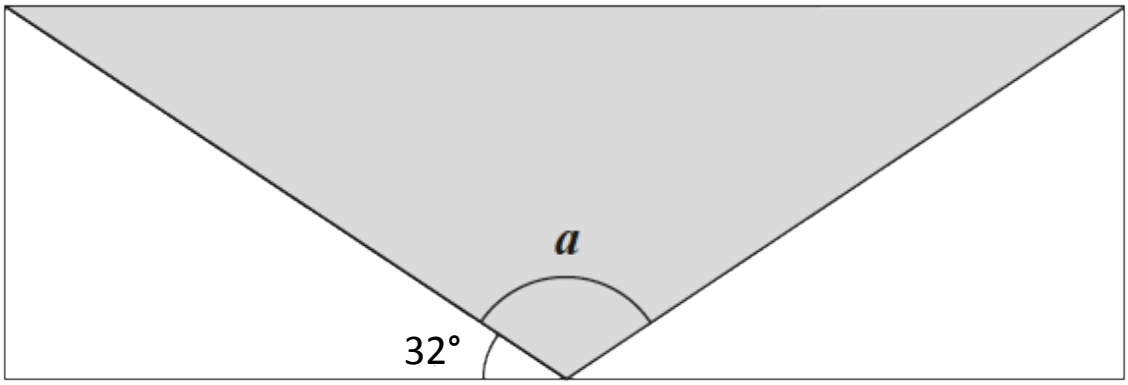

A shaded isosceles triangle is drawn inside a rectangle.

Not to scale

Calculate the size of angle a.

Show your method

a is °

2 marks

Copyright 2016 Emaths | www.emaths.co.uk | For Free Educational Use Only

15 Large pizzas cost £9.50 each.

Small pizzas cost £7.90 each.

6 children together buy 3 large pizza and 3 small pizzas.

They share the cost equally.

How much does each child pay?

Show your method

£

2 marks

Copyright 2016 Emaths | www.emaths.co.uk | For Free Educational Use Only

16 Seven chidren measure their heights.

Child	Height (cm)
Brian	142
Ray	154
James	143
Dale	139
Mel	142
Harry	141
Pierre	147

What is the mean height of the children?

Show your method

cm

2 marks

Copyright 2016 Emaths | www.emaths.co.uk | For Free Educational Use Only

17 100 girls and 250 boys were asked which kind of chocolate they like best.

These two pie charts show the results.

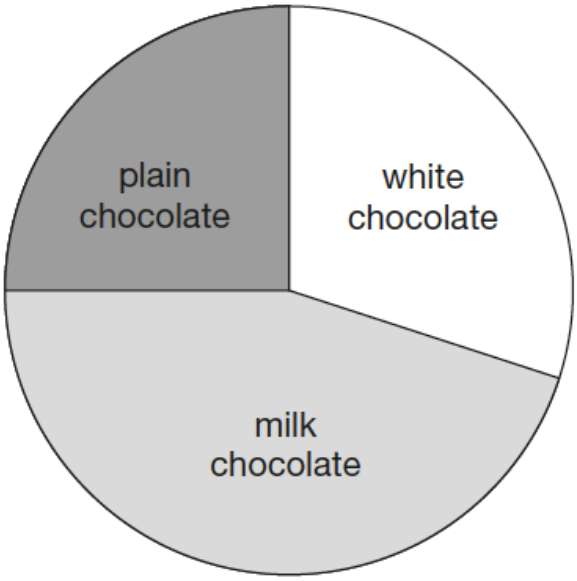

100 girls

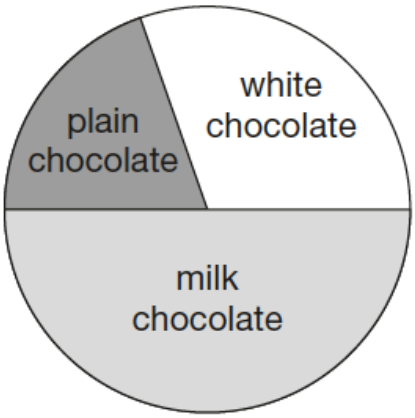

250 boys

Jonny says,

"The pie charts show that more girls than boys liked milk chocolate best."

Jonny is wrong.

Explain how you know.

1 mark

Copyright 2016 Emaths | www.emaths.co.uk | For Free Educational Use Only

18 One gram of gold costs £33.29

What is the cost of half a kilogram of gold?

Show your method

£

2 marks

19

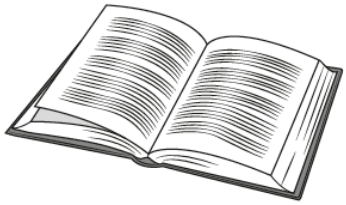

On Saturday, Lara read $\frac{2}{8}$ of her book.

On Sunday, she read the other 240 pages to finish her book.

How many pages are there in Lara's book?

Show your method

pages

2 marks

Copyright 2016 Emaths | www.emaths.co.uk | For Free Educational Use Only